NANYANG PRIMARY SCHOOL

2022
PRIMARY 6
MID-YEAR EXAMINATION

SCIENCE
(BOOKLET A)

Total Time for Booklets A and B: 1 h 45 min

INSTRUCTIONS TO CANDIDATES

1. Write your name and index number in the space provided.
2. Do not open this booklet until you are told to do so.
3. Follow all instructions carefully.
4. Answer all questions.
5. For each question from 1 to 28, four options are given.
   Indicate your choice in this booklet.
   Shade the correct oval (1, 2, 3 or 4) on the Optical Answer Sheet provided.

Name:_____( )

Class: Primary 6 ( )

Booklet A consists of 18 printed pages including this cover page.

Section A: Multiple Choice Questions [56 marks]

For each question from 1 to 28, four options are given. One of them is the correct answer.
Indicate your choice in this booklet and shade the correct oval (1, 2, 3 or 4) on the Optical Answer Sheet provided.

1. Glenda wanted to find out how a plant affects the amounts of gases in its surroundings at different times of a day. She placed the plant in a clear sealed container in a well-lit garden as shown below.

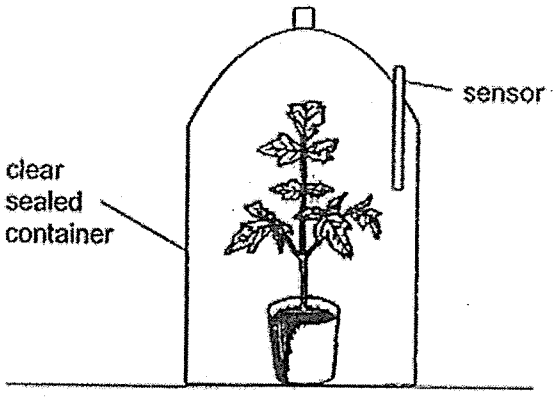

She recorded the amounts of two different gases, A and B, in the graph as shown below.

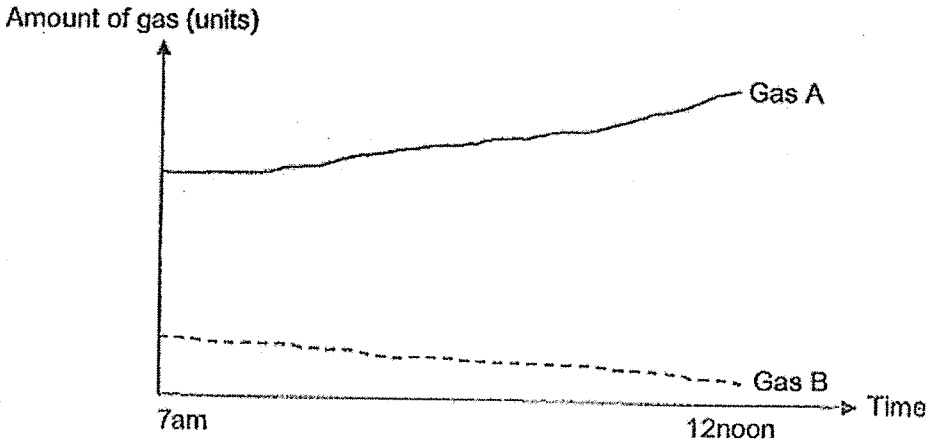

What could gases A and B most likely be?

	A	B
(1)	oxygen	nitrogen
(2)	oxygen	carbon dioxide
(3)	carbon dioxide	oxygen
(4)	carbon dioxide	nitrogen

2. Which of the following statements are true?

A All living things depend directly on plants for food.
B The Sun is the main source of energy for all living things.
C Energy is transferred from the Sun to plants during photosynthesis.
D Only water, oxygen and sunlight are needed for a plant to make food.

(1) A and C only
(2) A and D only
(3) B and C only
(4) B and D only

3.

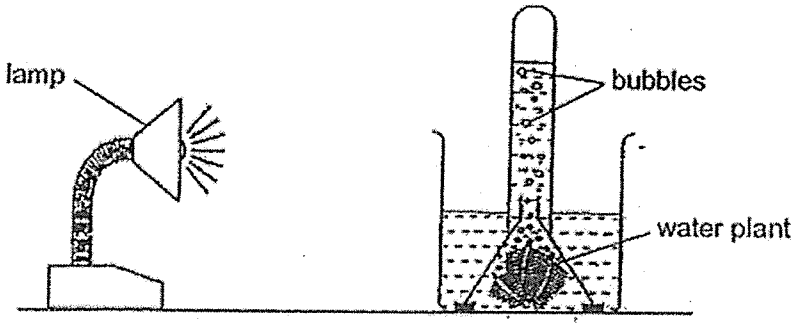

Zirui conducted an experiment in a dark room to find out how the amount of light affects the rate of photosynthesis. He used a device to count the number of bubbles produced by the water plant in three minutes.

Then he added a sheet of paper between the lamp and the water plant and counted the number of bubbles produced. He repeated this step until a total of 6 sheets of paper were used.

Which of the following graphs correctly shows his most likely observations?

(1)
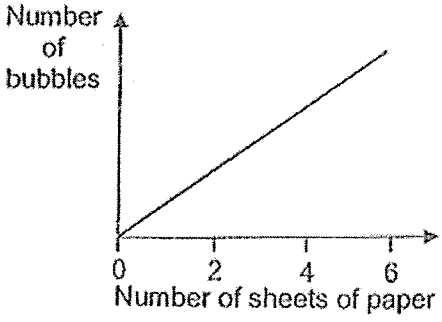

(2)
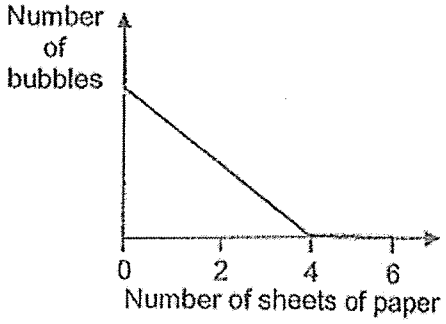

(3)
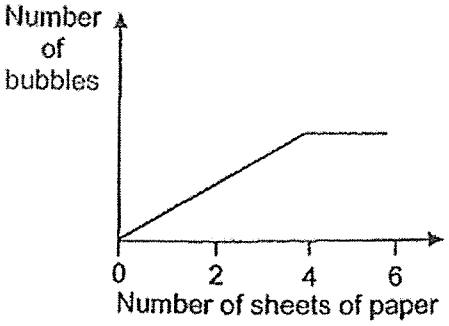

(4)
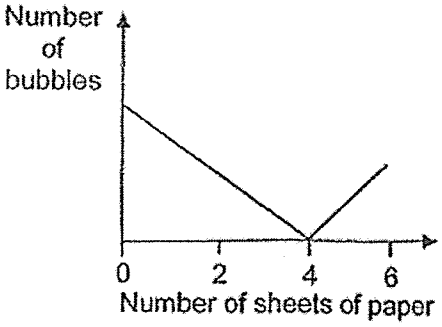

4.

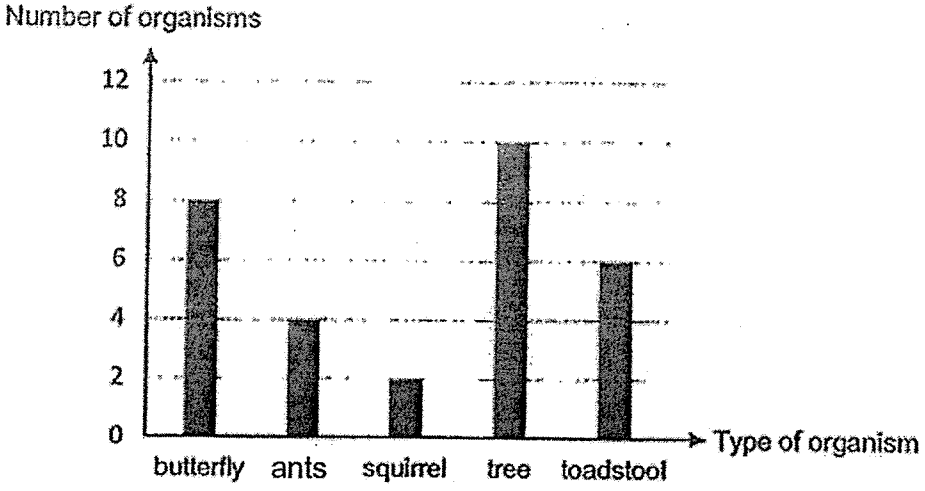

Diana counted the number of each type of organism she found in a garden and recorded her results in the graph below.

Which one of the following statements about this garden community is correct?

(1) There are 5 organisms in this garden.
(2) There are at least 4 populations of ants.
(3) This garden community consists only of the 3 types of animals.
(4) The trees are the main source of food for the animals in this garden community.

5.

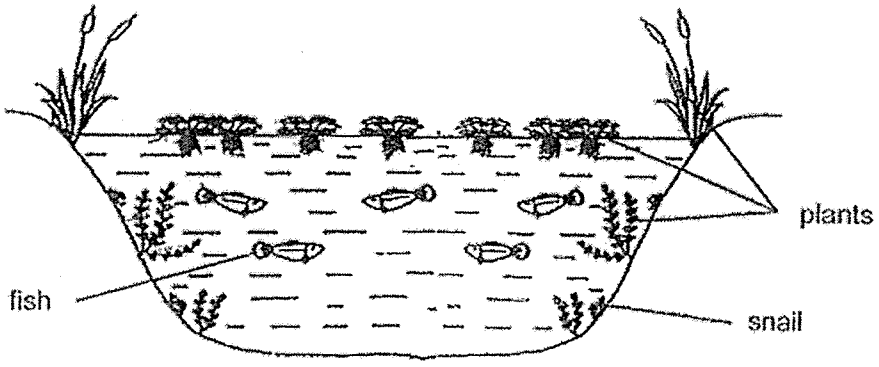

The diagram below shows a pond and the organisms living in it. The organisms depend on each other for survival.

Which one of the following statements correctly describes how the organisms benefit from each other?

(1) Fish provide oxygen for the plants and plants provide food for the fish.
(2) Snails provide oxygen for the plants and plants provide shelter for the snails.
(3) Fish provide carbon dioxide for the plants and plants provide food for the fish.
(4) Snails provide carbon dioxide for the plants and plants provide droppings for the snails.

6.

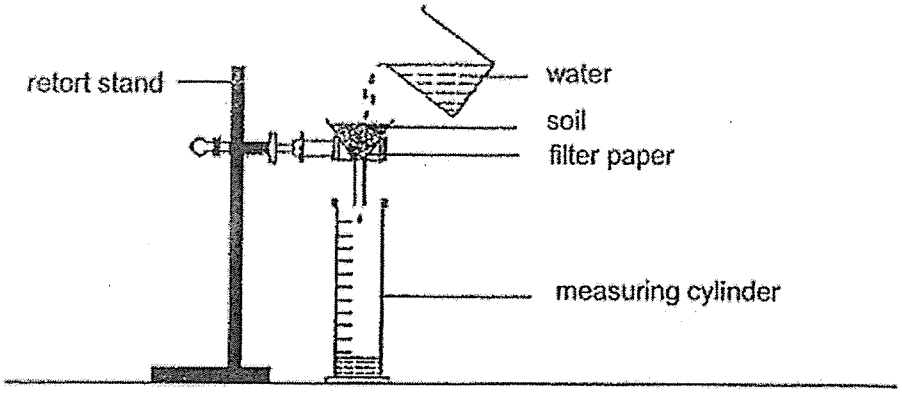

Jie Ying observed that mangrove plants are often found growing in soil that holds a lot of water. She tested four types of soil, A, B, C and D, by using the set-up as shown below.

She poured 50 ml of water into soil A. She then measured the amount of water collected in the measuring cylinder after 30 minutes.

Jie Ying repeated the experiment with the same amount of soils B, C and D.
She recorded the results in the table below.

Type of soil	Amount of water collected (ml)
A	38
B	20
C	24
D	18

Based on the results above, which soil is the most suitable for growing mangrove plants?

(1) A
(2) B
(3) C
(4) D

7. Hugo found the following organisms in a forest.

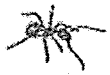
ant

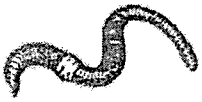
earthworm

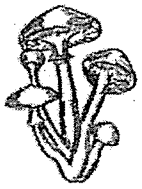
fungi

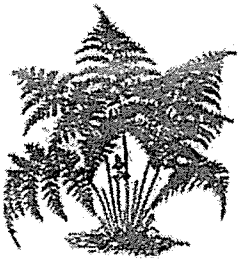
fern

Which of the above organism(s) is/are decomposer(s)?

(1) fungi only
(2) fungi and fern only
(3) ant and earthworm only
(4) earthworm and fern only

8.

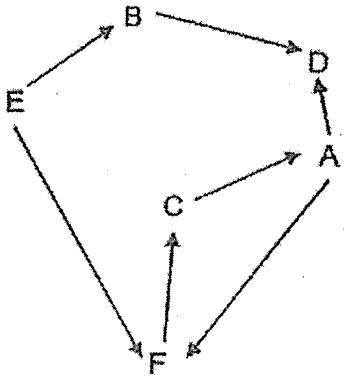

Study the food web below.

Which of the following about living things A to F in the food web above is correct?

	Food producer	Predator only	Prey only	Predator and prey
(1)	D	A and C	E	B and F
(2)	D	F	B and C	A and E
(3)	E	B and C	D	A and F
(4)	E	D	B	A, C and F

9. The food chain below shows how some organisms in a community depend on one another for survival.

plant → caterpillar → bird → snake

A large number of organism W was introduced to this habitat.

If organism W only fed on the birds, which one of the following graphs below shows the effect of this on the populations of the other organisms?

(1)

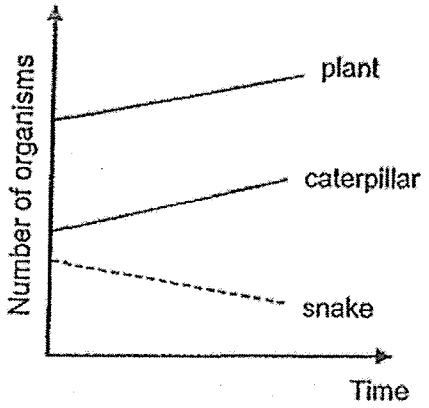

(2)

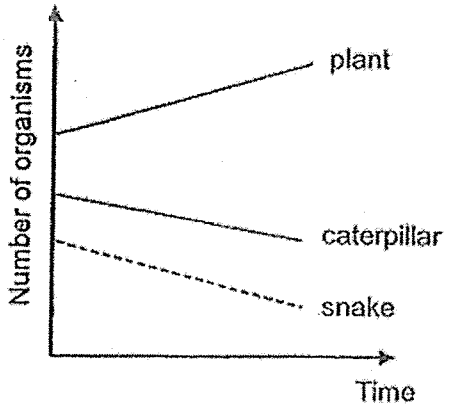

(3)

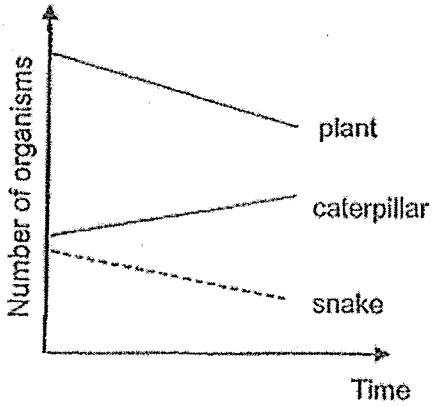

(4)

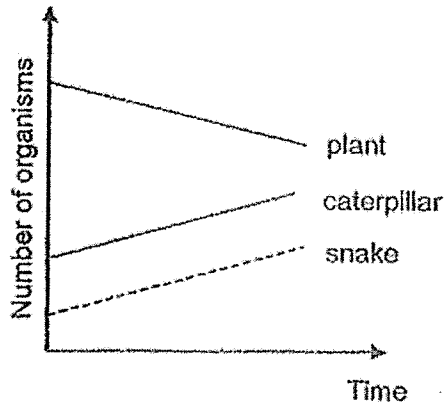

10. Zuresh observed the relationships between five types of organisms, P, Q, R, S and T, from the same community. He classified four of the types of organisms in the table below.

Predator only	Prey only	Predator and prey
T	Q and S	R

Which of the following food webs would most likely represent the relationships between the organisms in the community?

(1)
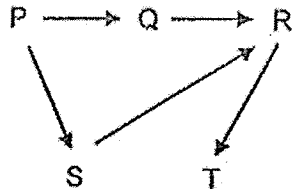

(2)
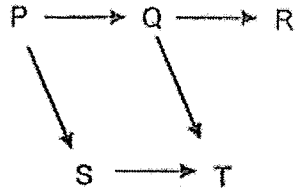

(3)
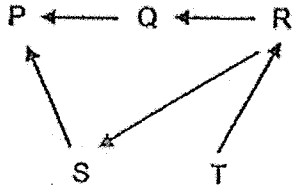

(4)
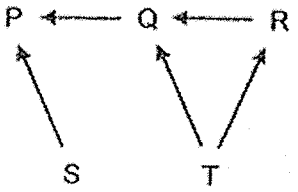

11.

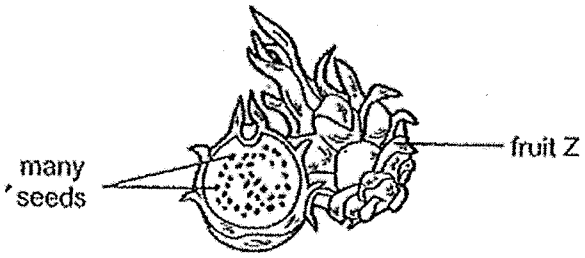

The diagram below shows the cross-section of fruit Z with many seeds.

Which of the following statements about the flower that fruit Z came from are correct?

P The flower has many ovaries.
Q The ovary of the flower contains many ovules.
R The seeds are formed when male reproductive cells fuse with the ovary.
S The flower undergoes pollination and fertilisation before fruit Z developed.

(1) P and Q only
(2) P and R only
(3) Q and S only
(4) R and S only

12.

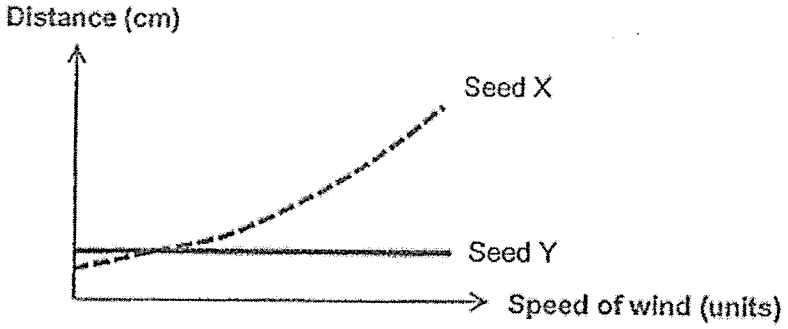

X and Y are two different types of seeds with different methods of dispersal. The graph below shows how the speed of wind affects the average distance the seeds are dispersed.

Which one of the following shows the most likely appearance of seeds X and Y?

	Seed X	Seed Y
(1)	hair	pod
(2)	pod	fibrous husk
(3)	fibrous husk	wing-like structure
(4)	wing-like structure	hair

13.

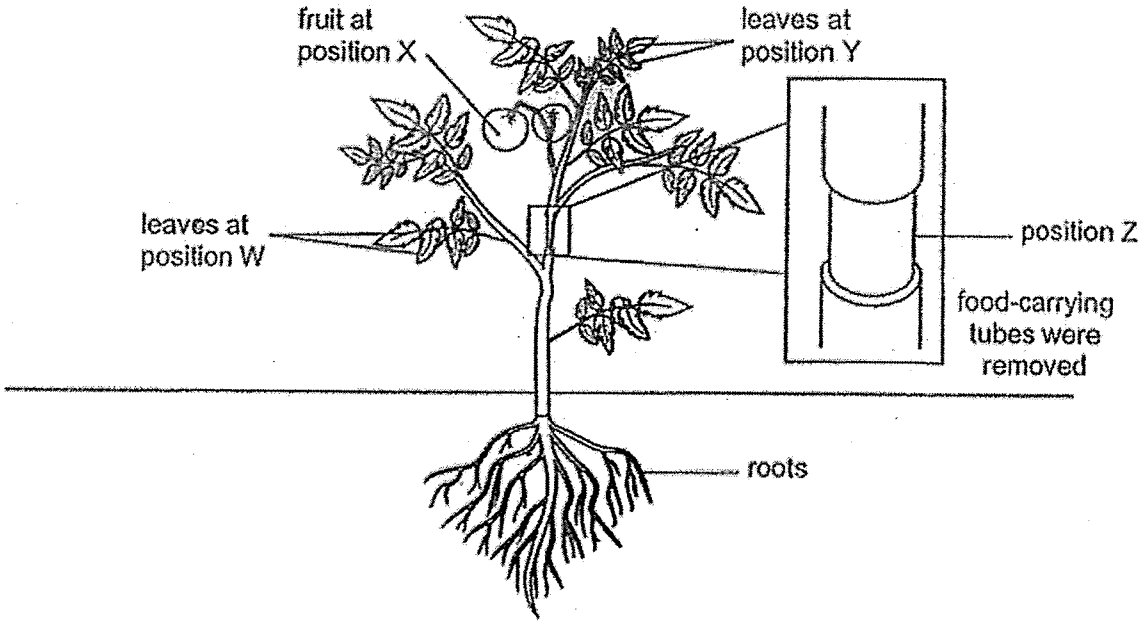

Aishah removed the food-carrying tubes of a plant at position Z as shown in the diagram below. The plant was watered daily.

Which of the following are possible observations of the plant after a few weeks?

A The fruit at position X grew bigger.
B The leaves at position W withered.
C The leaves at position Y remained green.

(1) A and B only
(2) A and C only
(3) B and C only
(4) A, B and C

14. Which of the following shows the correct comparison between inhaled air and exhaled air?

(1) There is less oxygen in exhaled air than inhaled air.
(2) There is more oxygen in exhaled air than inhaled air.
(3) There is less carbon dioxide in exhaled air than inhaled air.
(4) There is the same amount of carbon dioxide in exhaled air and inhaled air.

15.

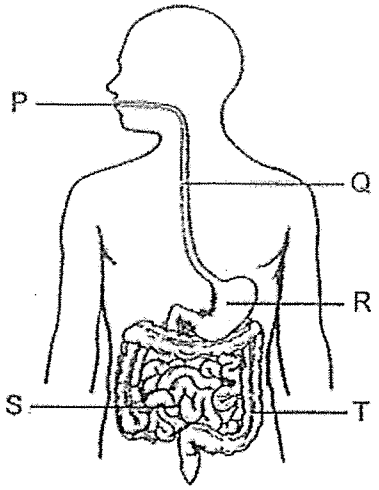

The diagram below shows the human digestive system.

Which of the following correctly identifies the parts where digestion of food takes place?

(1) P, Q and S only
(2) P, R and S only
(3) P, R and T only
(4) R, S and T only

16. Ruoling wanted to classify the four plants as shown below.

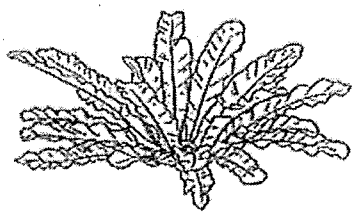
bird's nest fern

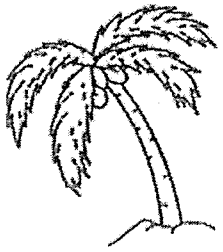
coconut tree

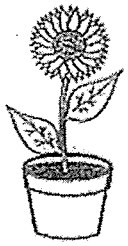
sunflower plant

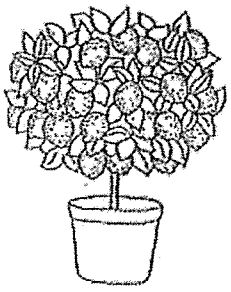
lime plant

Which one of the following questions can be used to classify the plants above into two groups?

(1) Can it make its own food?
(2) Does it reproduce by seeds?
(3) Does it need air, food and water?
(4) Can it respond to changes in its surroundings?

17. Substance X is a solid at 20°C and a gas at 180°C.

Which one of the following could be possible?

	Melting Point of X (°C)	Boiling Point of X (°C)
(1)	18	200
(2)	18	170
(3)	25	200
(4)	25	170

18.

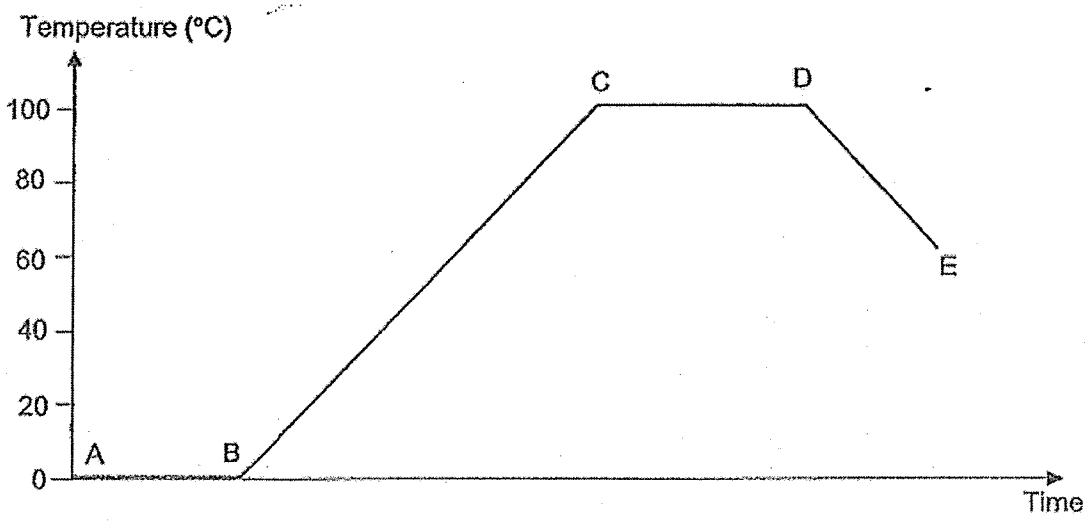

Geetha heated a beaker of ice for a length of time before removing the heat source. She recorded the changes in its temperature as shown in the graph below.

Which part(s) of the graph show(s) ice/water gaining heat?

(1) BC only
(2) AB and CD only
(3) AB, BC and CD only
(4) AB, BC, CD and DE

19. Which of the following does **not** involve energy conversion?

(1) Typing on the computer.
(2) Keeping a lit candle burning.
(3) Capturing light in solar panels.
(4) Leaving a cup of hot water to cool.

20.

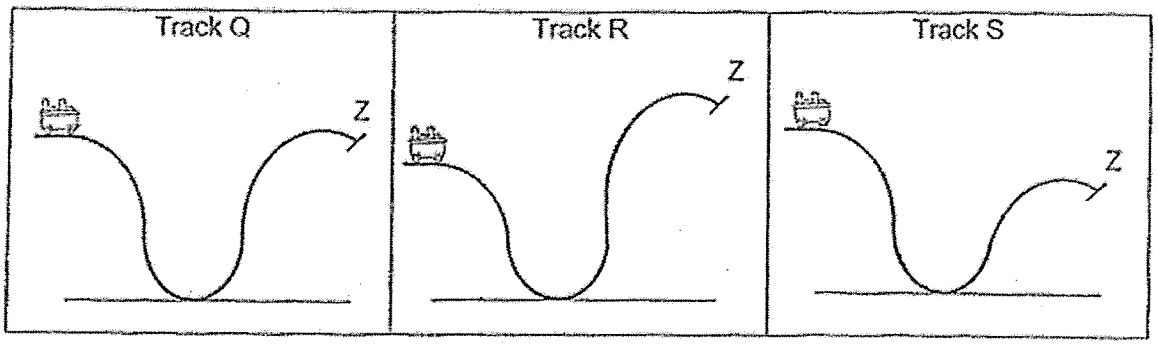

The diagram below shows a cart at the starting position of three tracks, Q, R and S.

On which track(s) will be the cart be able to reach point Z?

(1) Q only
(2) S only
(3) Q and S only
(4) Q, R and S

21.

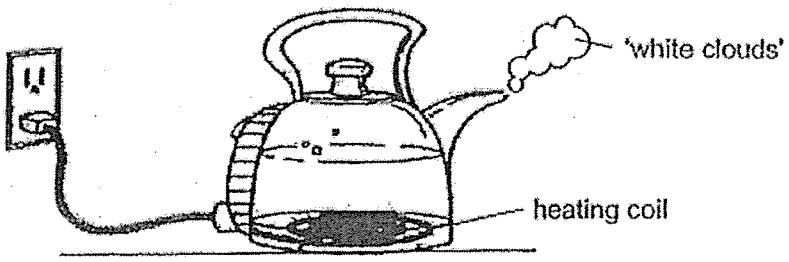

Mdm Sarina used an electric kettle to boil some water as shown in the diagram below. When the water boiled, she heard a whistling sound from the kettle.

Which of the following shows the correct energy changes that took place at different parts of the set-up?

	Electrical wire		Heating coil		Steam rising		Whistling kettle
(1)	heat energy	→	electrical energy	→	potential energy	→	sound energy
(2)	heat energy	→	electrical energy	→	kinetic energy	→	potential energy
(3)	electrical energy	→	heat energy	→	potential energy	→	potential energy
(4)	electrical energy	→	heat energy	→	kinetic energy	→	sound energy

22.

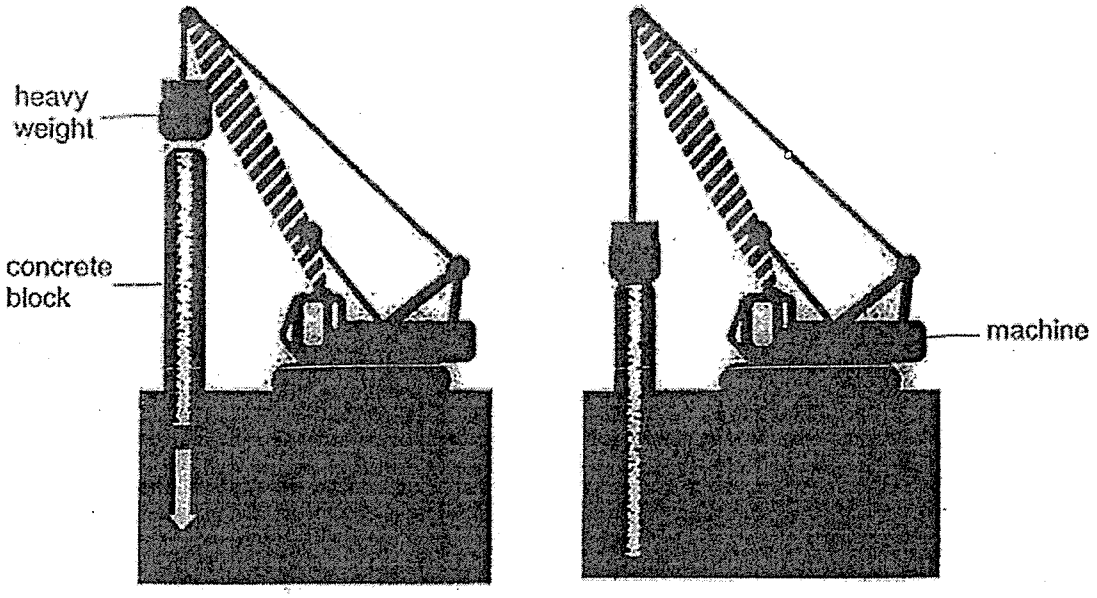

When constructing buildings, concrete blocks have to be pushed into the ground by heavy weights as shown in the diagram below.

The weight is lifted up by a machine and then released to hit the concrete block.

Which of the following would enable the weight to push the block deeper into the ground?

A Use a weight of greater mass.
B Apply oil on the bottom of the weight.
C Raise the weight to a greater height before release.
D Move the weight closer to the concrete block before release.

(1) A and C only
(2) A and D only
(3) B and C only
(4) B and D only

23.

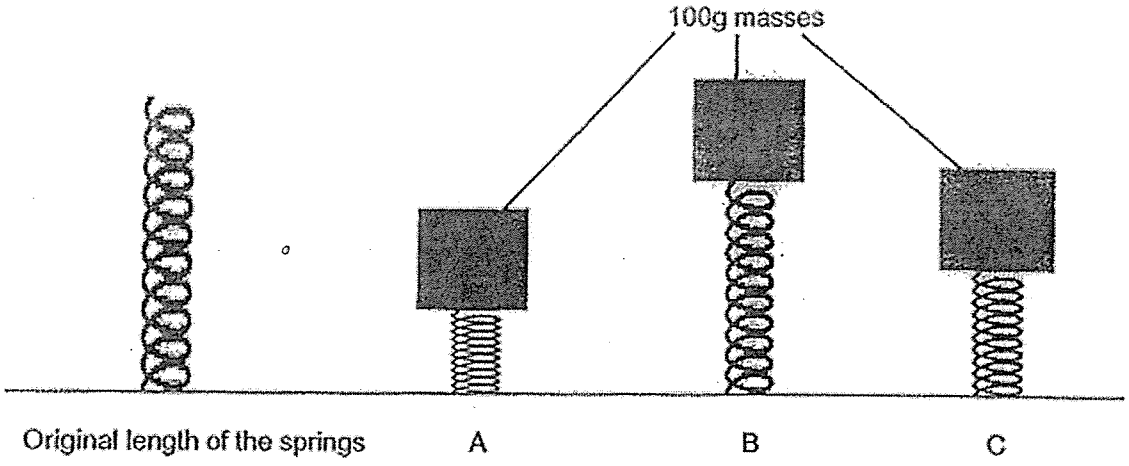

Louisa conducted an experiment on three springs of equal lengths at first, A, B and C. She placed identical 100g masses on all three springs. Her observations are as shown below.

Which of the following correctly shows how the three springs will be stretched with identical masses hung from each spring?

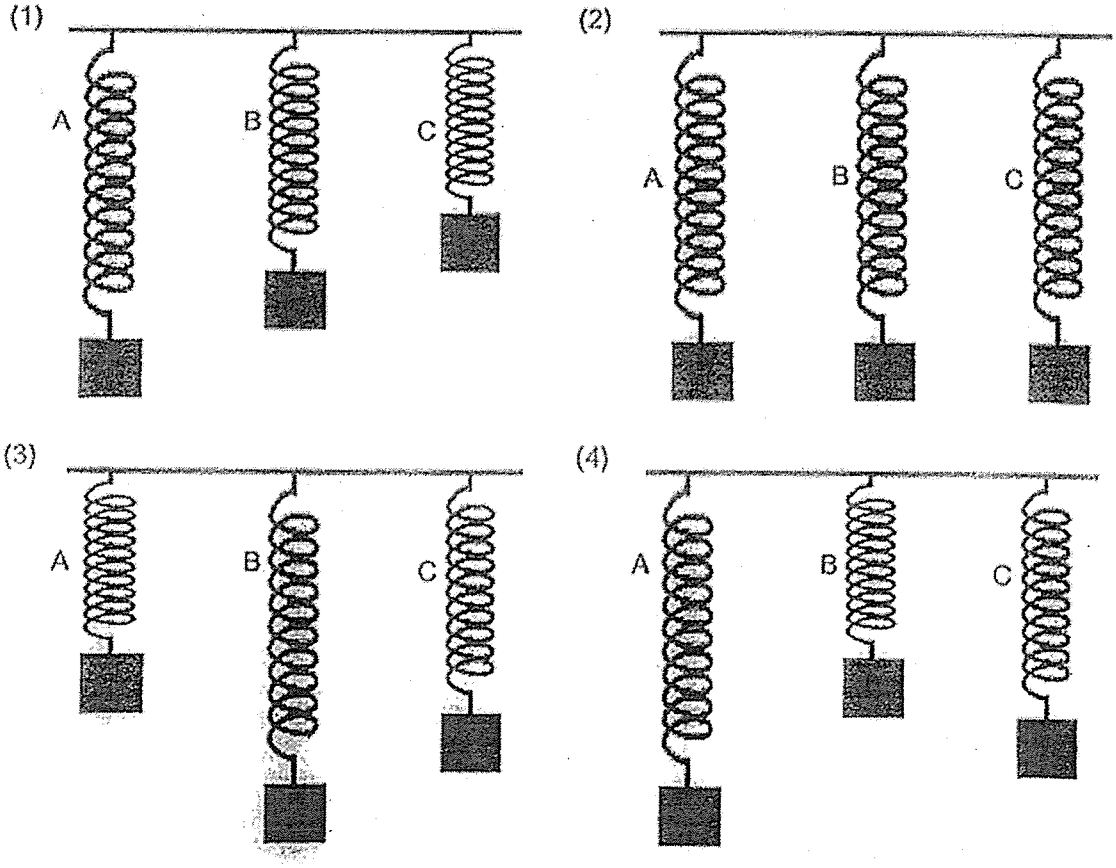

24.

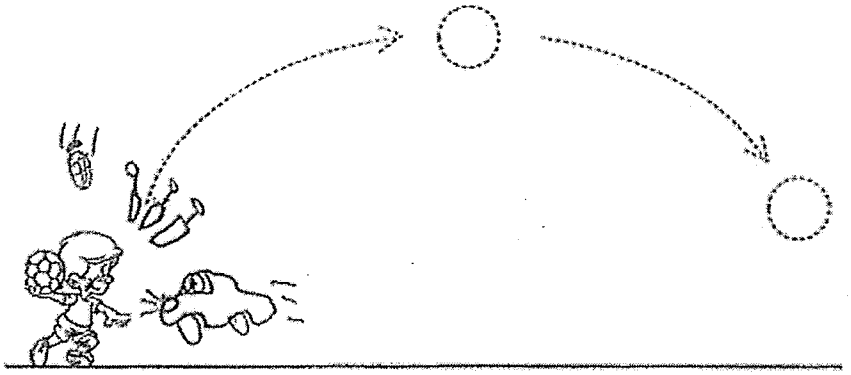

The diagram below shows Alan throwing a ball into the air.

Which of the following describes the effect of the force Alan exerted at the start?

(1) The force changed the shape of the ball.
(2) The force caused the ball to start moving.
(3) The force caused the ball to stop moving.
(4) The force decreased the speed of the ball.

25.

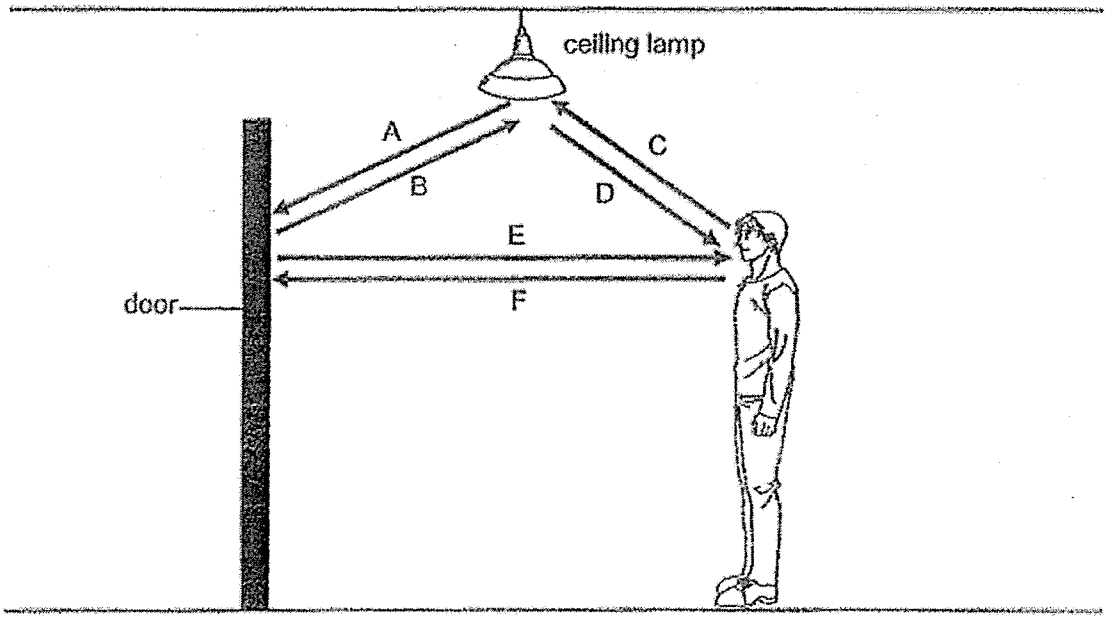

Peter stood in front of a door.

Which of the arrows show the correct direction of light rays that will enable Peter to see the door?

(1) A and E only
(2) B and F only
(3) A, C and E only
(4) B, D and F only

26.

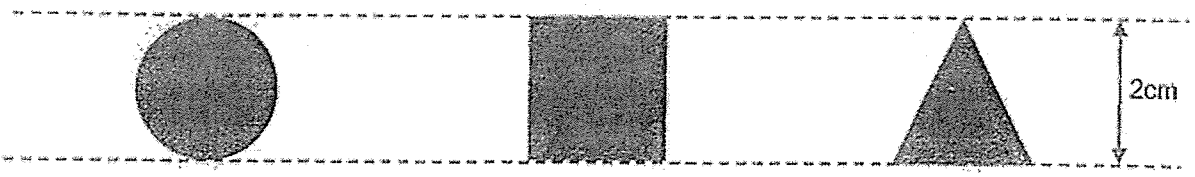

Sheena cut out some shapes from a piece of cardboard as shown below. The shapes had the same height and width.

She then hung the shapes in a straight line at positions D, E and F as shown in the diagram below.

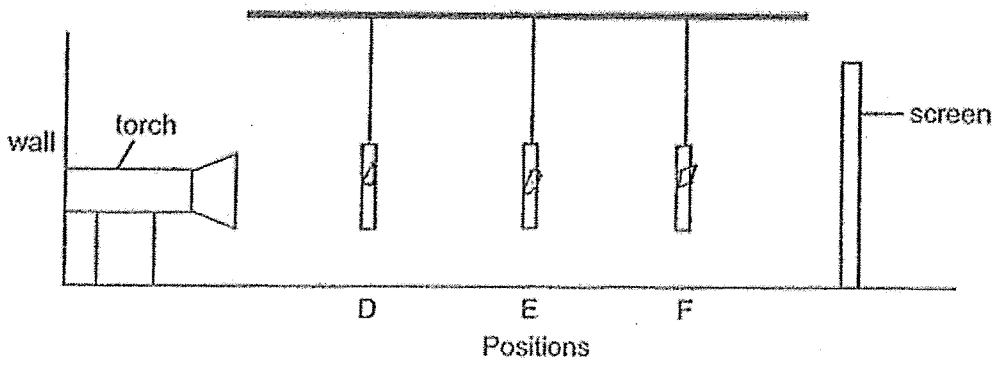

The following shadow was cast on the screen.

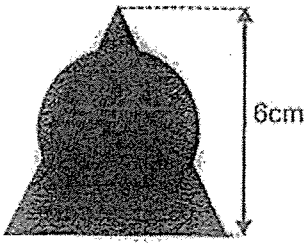

Based on the shadow formed, which of the following shows the correct positions of the shapes in the set-up above?

	Position D	Position E	Position F
(1)	●	▲	■
(2)	▲	●	■
(3)	■	●	▲
(4)	▲	■	●

27.

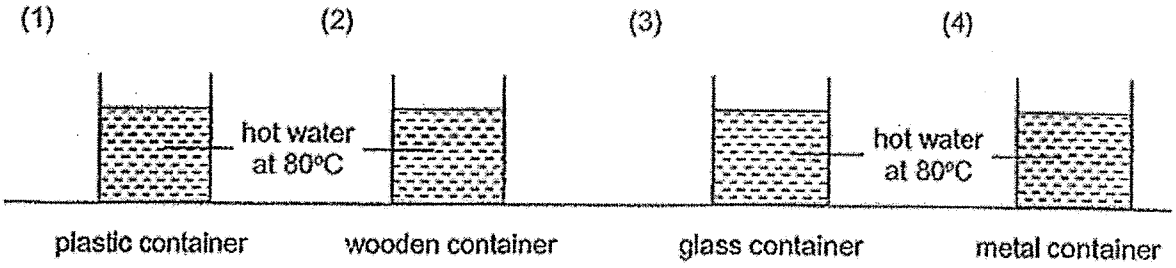

Equal volumes of hot water at 80°C were poured into four identical containers of different materials.

Which of the following containers will most likely contain water at the lowest temperature after two hours?

28.

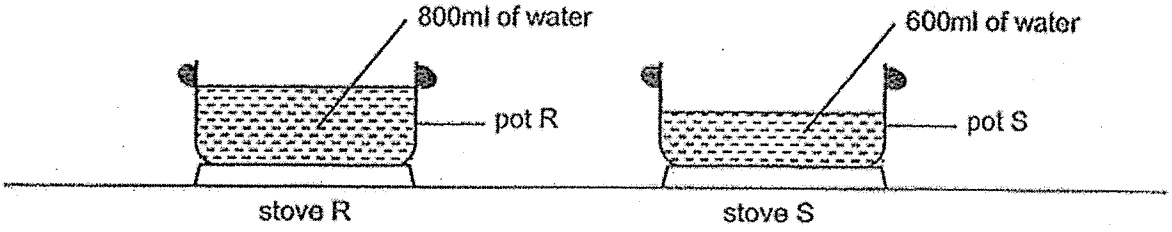

Two similar-sized pots, R and S, were placed on similar-sized stoves as shown below. 800ml of water was poured into pot R while 600ml of water was poured into pot S. The stoves were turned on at the same time.

The water in both pots took the same amount of time to reach boiling point.
Which of the following could have resulted in this observation?

A Stove R gave out more heat than stove S.
B Pot R was a better conductor of heat than pot S.
C The water in pot R had more heat than the water in pot S at the start.
D The water in pot S was at a higher temperature before the stoves were turned on.

(1) A and D only
(2) C and D only
(3) A, B and C only
(4) B, C and D only

~ END OF BOOKLET A ~

NANYANG PRIMARY SCHOOL

2022
PRIMARY 6
MID-YEAR EXAMINATION

SCIENCE
(BOOKLET B)

Total Time for Booklets A and B: 1 h 45 min

INSTRUCTIONS TO CANDIDATES

1. Write your name and index number in the space provided.
2. Do not open this booklet until you are told to do so.
3. Follow all instructions carefully.
4. Answer all questions.
5. Write your answers to Questions 29 to 40 in the spaces provided.

Booklet A:		56
Booklet B:		44
Total:		100

Name: _____ ( )

Class: Primary 6 ( )

Parent's signature: _____

Please sign and return the paper the next day. Any queries should be raised at the same time when returning the paper.

Booklet B consists of 15 printed pages excluding this cover page.

Section B: Open-Ended Questions [44 marks]
Write your answers to questions 29 to 40 in the spaces provided.

29.

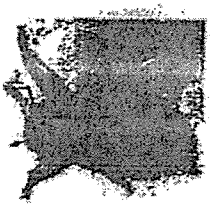

The diagram below shows organism K. The young of organism K feeds on leaves.

Ayu conducted an experiment to find out the effects of the surrounding temperature and the amount of water vapour in the air on the number of eggs hatched by organism K over a period of time.

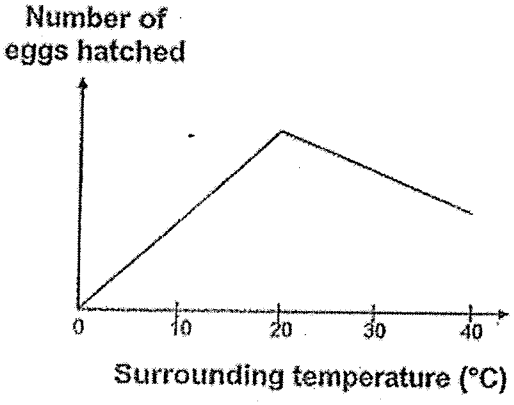

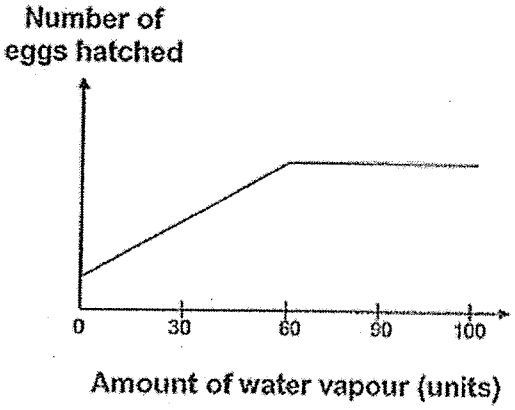

The graph below shows the results of her experiment.

(a) Based on the results above, suggest how Ayu could ensure the most number of eggs hatched over a period of time? Explain your answer. [2]

Organism K lays its eggs, which hatch into larvae, on the leaves of plants. The larvae grow in size after some time.

(b) Explain how laying its eggs on leaves increases the chances of survival of organism K's young. [1]

3

30.

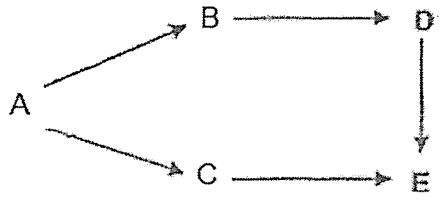

Organisms A, B, C, D and E form a food web in their habitat as shown below.

(a) How many food chains are there in the food web above? [1]

(b) State a physical condition in the above habitat that is likely to affect the population of organism A. [1]

(c) What would happen to the population of organism B if all the organism E are removed from the habitat? Explain your answer. [2]

4

31.

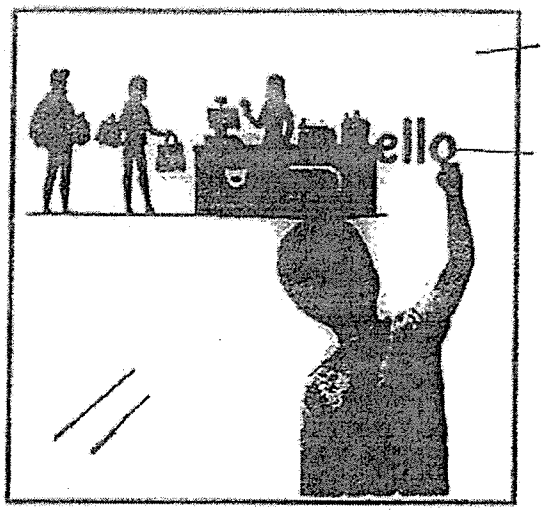

Carl waited outside a store for his parents. He noticed that there were water droplets on the window and he used his finger to write a message on it.

display window of store

writing

(a) Explain clearly why there were small droplets of water on the store window. [2]

(b) Before leaving, Carl noticed that his writing had disappeared. Explain why. [1]

3

32.

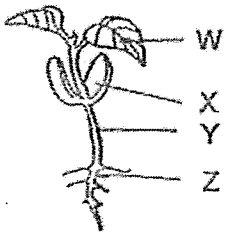

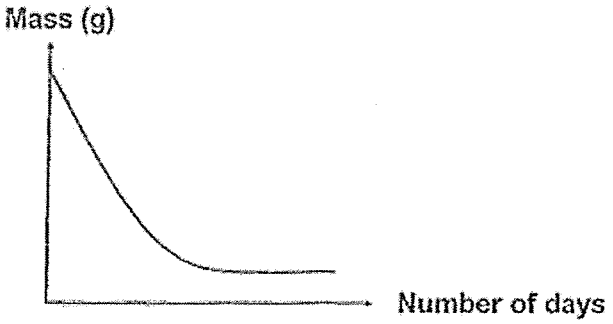

The diagram below shows young plant G.

The graph below shows the changes in the mass of one part of young plant G as it develops and grows.

(a) Which one of the plant parts, W, X, Y or Z, does the above graph most likely represent? Explain your answer. [2]

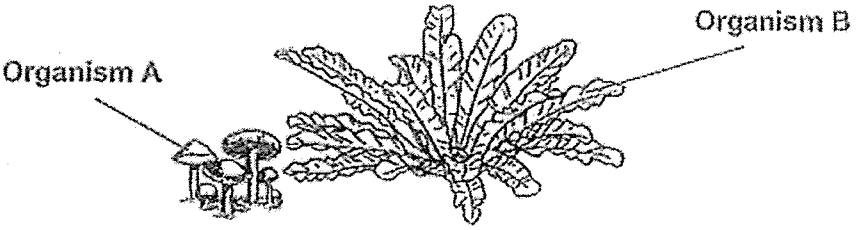

Kaiting found the following organisms growing in a park.

(b) Based on how they reproduce, state a similarity between organisms A and B. [1]

(c) Based on how they obtain food, state a difference between organisms A and B. [1]

4

33.

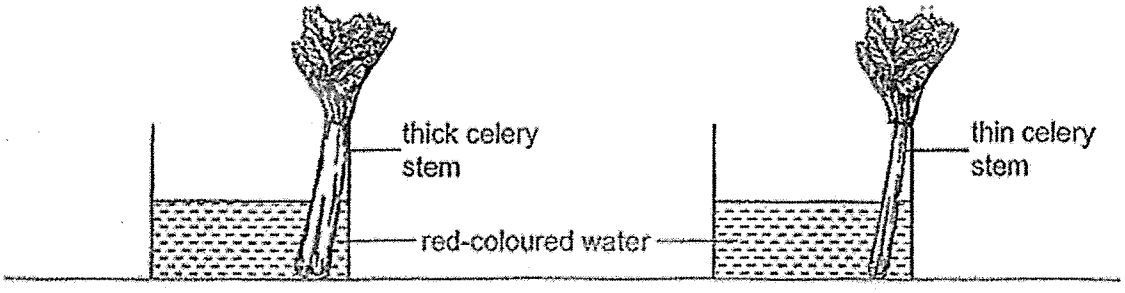

Two celery stalks were placed in red-coloured water as shown below. The colour of the leaves was then observed after three hours.

(a) State the aim of the experiment. [1]

After three hours, the leaves of both stalks were stained red.

(b) Explain how the red-coloured water could get to the leaves. [1]

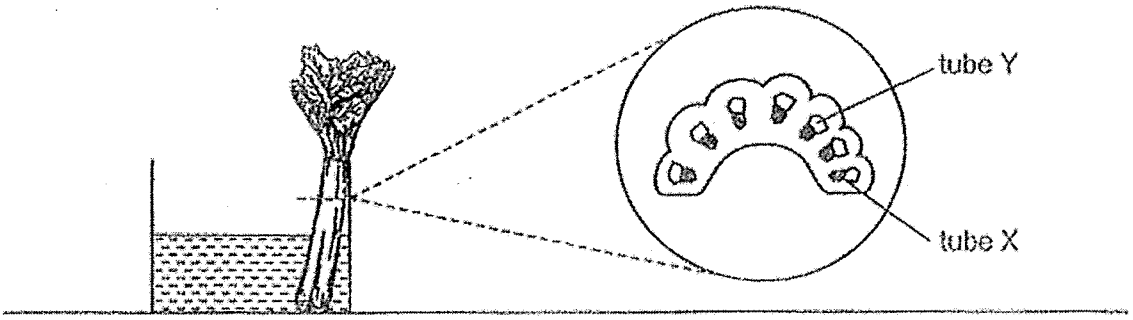

The stem of the thick celery stalk was then cut. The cut section of the stem is shown below. Tube X turned red but tube Y did not.

Cut section of the celery stem

(c) Identify tube Y and state its function. [1]

3

34.

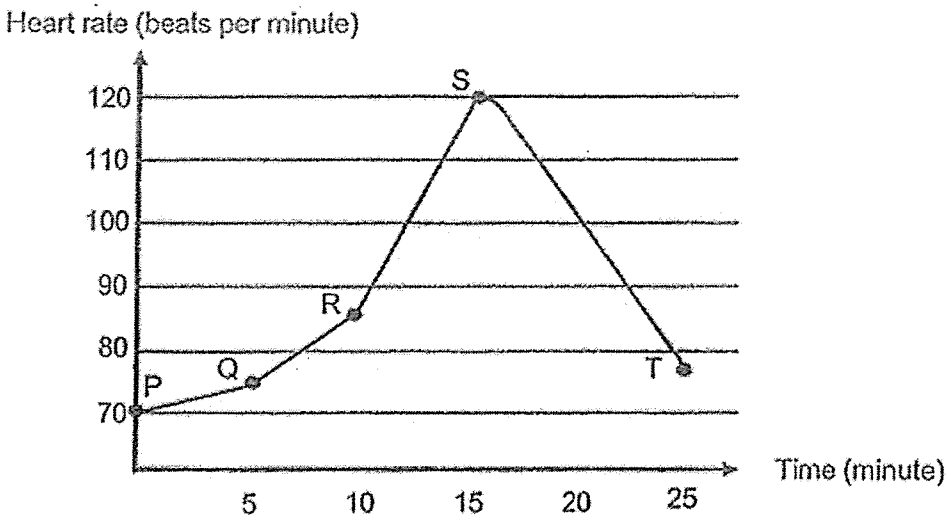

The graph below shows the changes in Mirabel's heart rate over time when she went running.

(a) Based on the graph, describe the changes in her heart rate during her 25-minute run. [1]

(b) Based on the graph, explain how Mirabel's heart rate changed after point S. [2]

3

35.

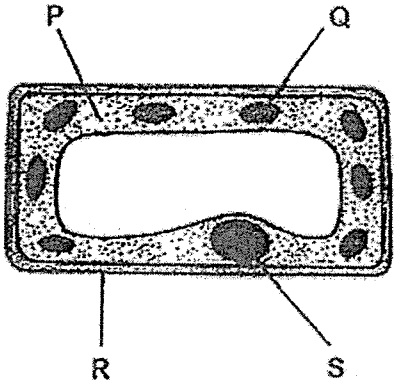

The diagram below shows a plant cell.

(a) (i) Which part(s), P, Q, R and/or S, is/are present in all plant cells but not in animal cells? [1]

(ii) State a function of the part(s) that you have stated in (i). [1]

(b) Is the cell shown above from the leaf or from the root of a plant? Explain your answer. [1]

3

36. (a) State two functions of the small intestine. [2]

(i) _____

_____

(ii) _____

_____

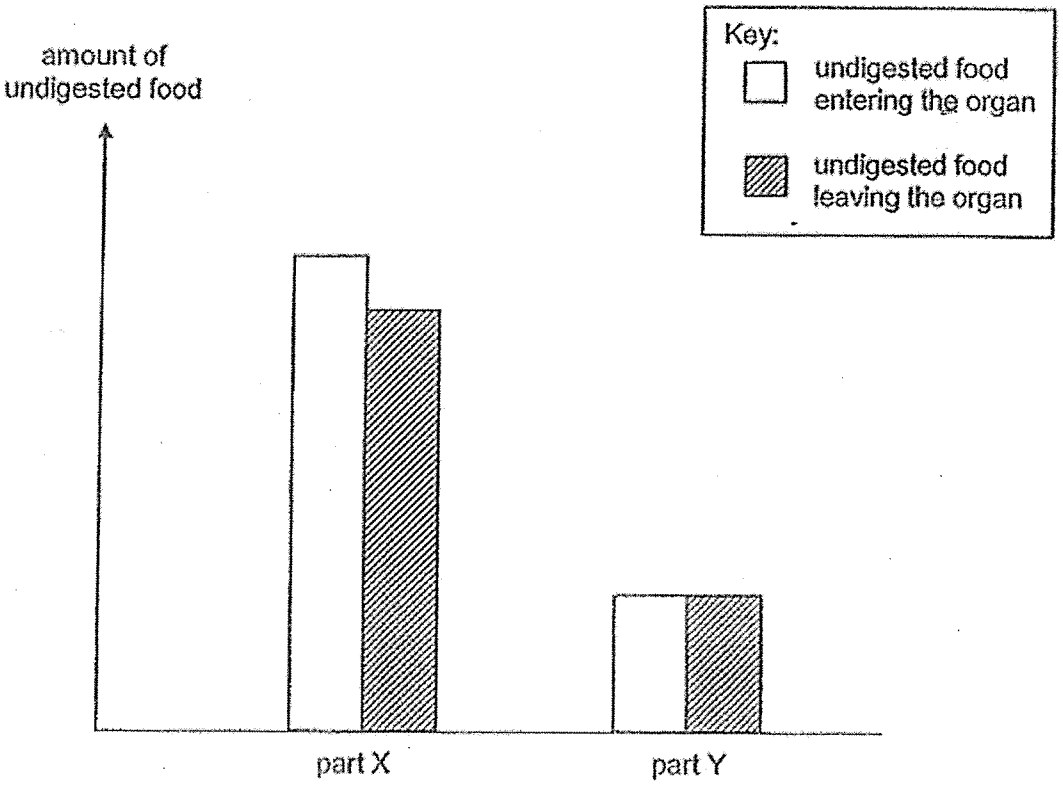

The graph below shows the amount of undigested food entering and leaving two parts of the human digestive system after a meal.

Parts of the human digestive system

(b) Based on the graph above, which part, X or Y, represents the large intestine? Explain your answer. [1]

_____

_____

3

37.

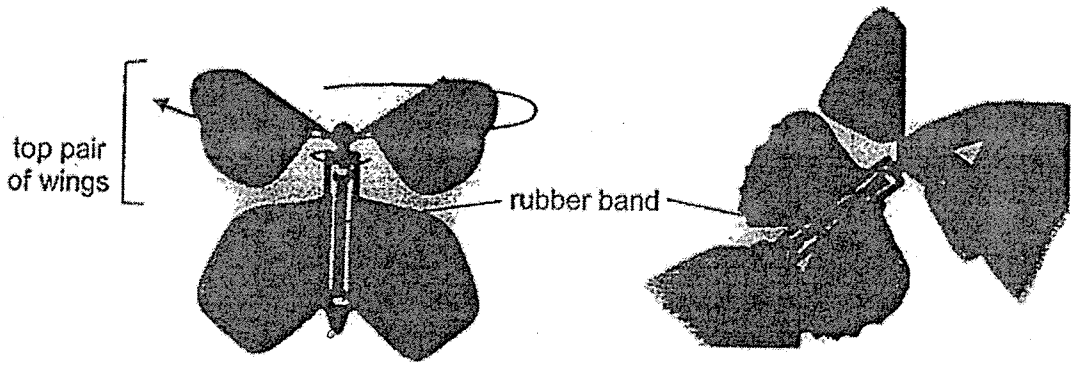

Chong Han had a toy as shown in the diagram below. The top pair of wings could be turned to wind up a rubber band in the centre.

He turned the wings a few times before releasing the toy into the air at the starting point marked on the ground. He observed that the wings turned noisily and the toy moved for a short while before falling to the ground.

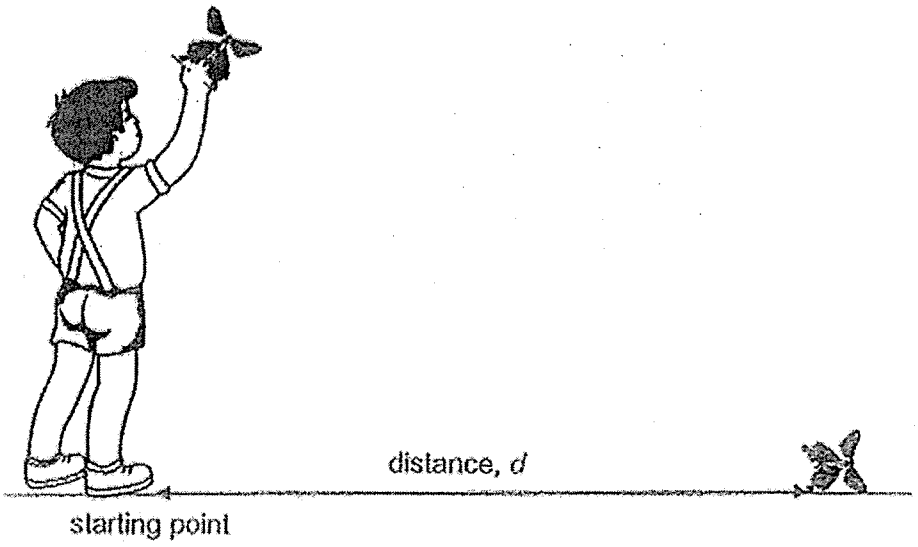

Chong Han then repeated what he did, increasing the number of times he turned the wings each time.

He measured the distance the toy travelled and recorded his results in the table below.

Number of turns	5	10	15	20	25	30
Distance, *d*, travelled by the toy (cm)	25.3	41.7	58.1	75.0	74.8	75.2

(a) Which part of the toy provided the source of energy that made it work? [1]

_____

(b) State the forms of energy for the energy conversion in the toy when it was released. [1]

potential energy → [energy] + [energy] + [energy]

(toy before release) (toy after release)

(c) Based on the results shown above, what was the relationship between the distance moved by the toy and the number of turns made to the wings? [2]

_____

_____

(d) Without making changes to the toy, suggest one way that Chong Han could make his results more accurate. [1]

_____

_____

5

38. (a) State how shadows are formed. [1]

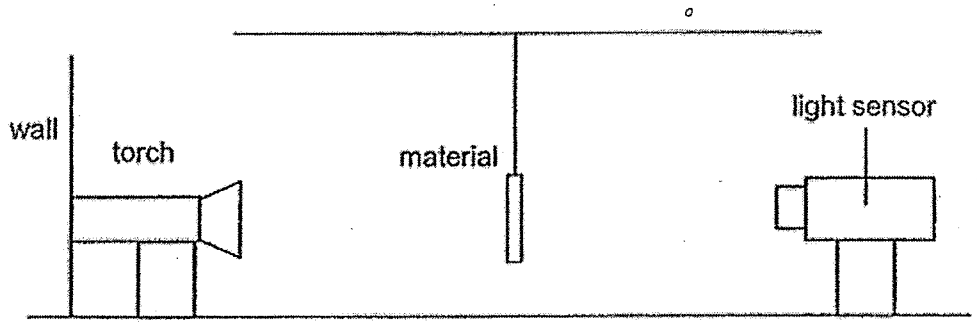

Edward is preparing for a puppet show. He was given four stiff materials, P, Q, R and S, to make his puppets. He wanted to find out how much light could pass through the materials and prepared the set-up below.

He placed each material between the torch and the light sensor and recorded the amount of light detected by the sensor. The table below shows his results.

Material	Amount of light detected (units)
P	50
Q	300
R	250
S	150

He wanted to make puppets that cast dark shadows on the screen.

(b) Based on the table above, which material should he choose to make his puppets so that they will cast the darkest shadows on the screen? Explain your answer. [2]

3

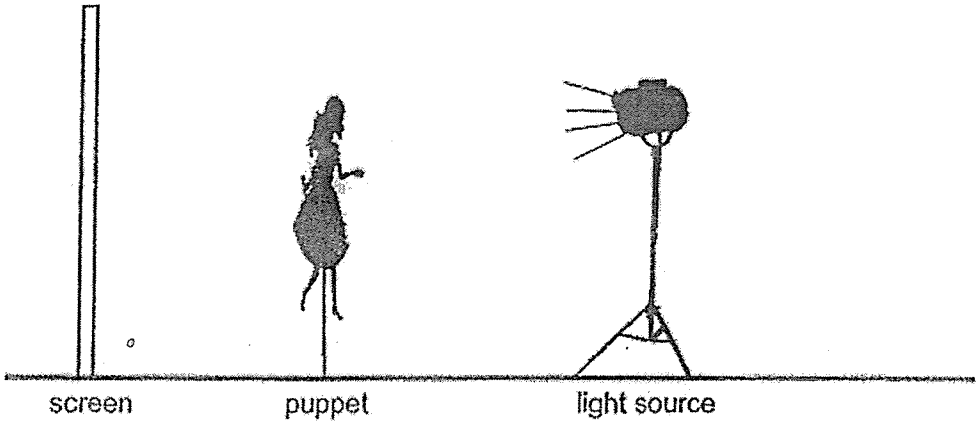

After making his puppets, Edward observed that the size of the shadow changed as he moved the puppet such that it is at different distances from the light source.

The screen is fixed to the ground.

(c) What can Edward do to increase the size of the shadow cast on the screen by the puppet? [1]

1

39. (a) What is a force? [1]

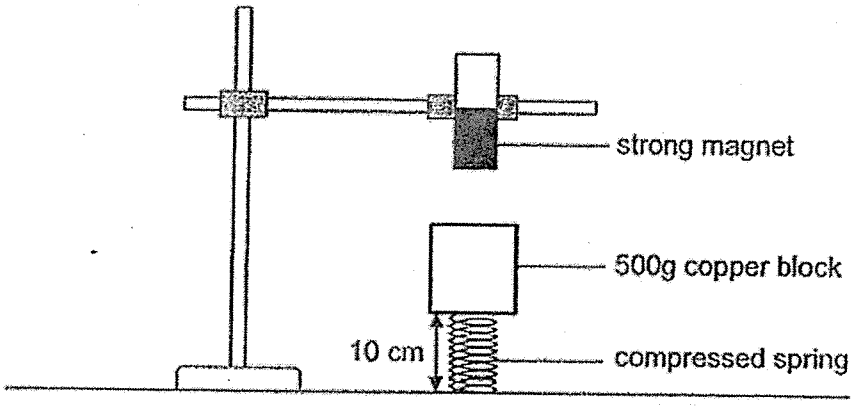

Mabel set up an experiment. She glued the spring to the table as shown below. She then attached a copper block on the spring. The length of the compressed spring was 10cm.

(b) State the force(s) acting on the copper block. [1]

Mabel then removed the 500g copper block and attached a 500g iron block.

(c) What would Mabel observe about the length of the spring? Explain her observation. [2]

Finally, she replaced the iron block with a 500g magnet. She observed that the length of the spring was less than 10cm.

(d) Explain her observation. [1]

5

40.

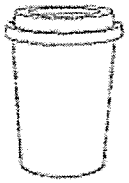

Lauren bought a hot drink which was served in a cup as shown below.

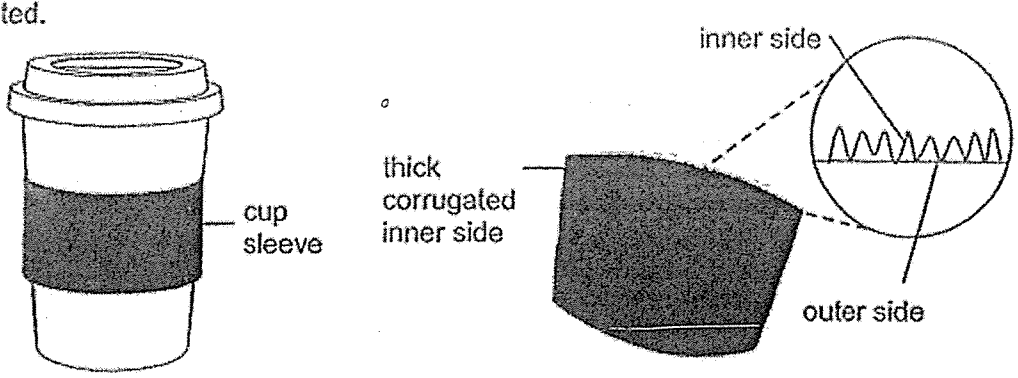

Lauren held the cup and almost scalded her fingers. The stall holder offered her a cup sleeve to put around her cup as shown below. She noticed that the inner side of the cup sleeve was corrugated.

(a) Explain how the corrugated inner side of the cup sleeve will prevent Lauren from scalding her fingers. [2]

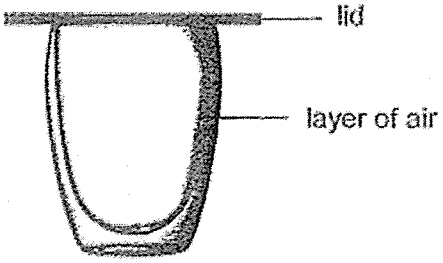

When Lauren got home, she poured a cold drink into a double-walled cup to keep it cold for a long time. The double-walled cup has a layer of air between the two walls of the cup as shown below.

(b) Explain how the double walled cup helps to keep her cold drink cold for as long as possible. [2]

~ END OF BOOKLET B ~

4

Nanyang Primary School
P6 SCIENCE MID YEAR EXAM 2022
SUGGESTED ANSWER KEY

Section A

1	2	6	4	11	3	16	2	21	4	26	2
2	3	7	1	12	1	17	4	22	1	27	4
3	2	8	4	13	2	18	3	23	4	28	3
4	3/4	9	3	14	1	19	4	24	2		
5	3	10	1	15	2	20	2	25	1		

Section B

Qn	Answer
29a	Set the temperature at 20°C and the amount of water vapour in the air at 60 units or more.
29b	The larvae will feed on the leaves once they are hatched from the eggs.
30a	3
30b	Sunlight/ water/ oxygen/ carbon dioxide
30c	B will decrease. Organisms C / D will have no predators so population of organisms C / D will increase. There will be more C/D feeding on organism B.
31a	Warmer water vapour outside the store come into contact with the cooler surface of the window, lose heat and condense into water droplets.
31b	Water droplets had formed again in the space where Carl wrote.
32a	Part X. Its mass decreased over time as the food stored in Part X is used by the young plant.
32b	Both reproduce by spores.
32c	Organism A feeds on living things, dead or alive. Organism B makes its own food/ photosynthesize.
33a	To find out how the thickness of the celery stem affects the colour of the leaves.
33b	Water- carrying tubes transport the red- coloured water to the leaves.
33c	Food-carrying tube transports the food made by the leaves to all parts of the plant.
34a	In the first 15 minutes, her heart rate increased. After 15 minutes, her heart rate decreased.
34b	After point S, her heart rate decreased. Her heart pumped blood slower to transport oxygen and digested food slower to all parts of the body.

35 ai aii	Part R Gives the cell its shape/ supports the cell.
35b	Leaf cell. It has chloroplasts for the leaves to trap light to make food / which the roots do not have as they do not make food.
36 ai aii	It digests food/ breaks food down into simpler substances. It absorbs digested food into the blood.
36b	Part Y. The amount of undigested food entering and leaving part Y is the same. No digestion takes place in the large intestine.
37a	Rubber band
37b	potential energy → Kinetic energy + heat energy + sound/ potential energy
37c	As the number of turns increases from 5 to 20, the distance travelled by the toy increases. After 20 turns, as the number of turns increases, the distance travelled by the toy remains the same.
37d	Release the toy from the same height /Ensure that each turn is made to the same degree.
38a	Shadows are formed when light is blocked by an object.
38b	Material P. The least amount of light is detected hence P blocks the most light.
38c	Move the puppet closer to the light source/ Move the light source closer to the puppet.
39a	A force is a push or a pull.
39b	Gravitational force and elastic spring force.
39c	The spring would increase in length/ compress less. Iron is a magnetic material and it will be attracted to the strong magnet.
39d	The like poles of the magnets were facing each other so they repelled.
40a	It reduces the exposed surface area of the hot cup in contact with her fingers. Her fingers will gain less heat from the hot cup. OR There were air spaces between the inner and outer side. Air is a poor conductor of heat. Heat will be conducted from the hot cup to her fingers slower.
40b	Air is a poor conductor of heat. Heat is conducted from the surroundings to the cold drink slower.